Matching Addition

Name:

Express the visual problem as an equation with answer.

1) 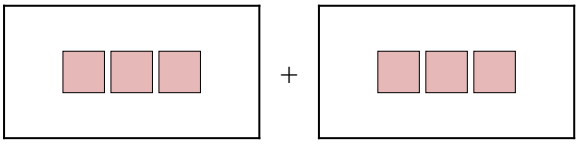

2) 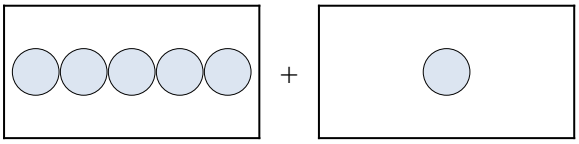

3) 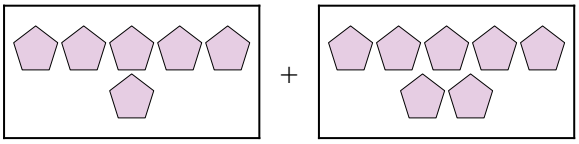

4) 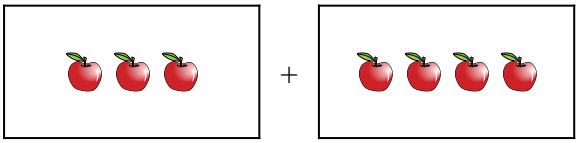

5) 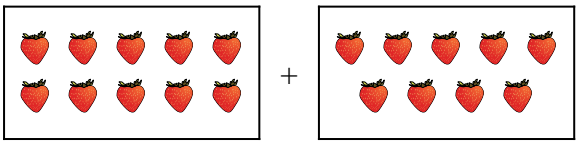

6) 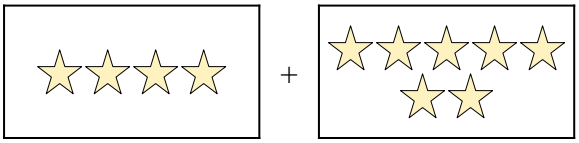

7) 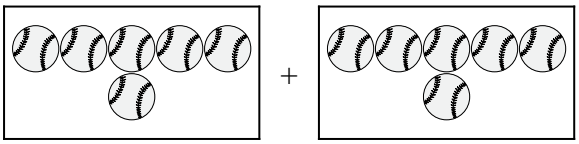

8) 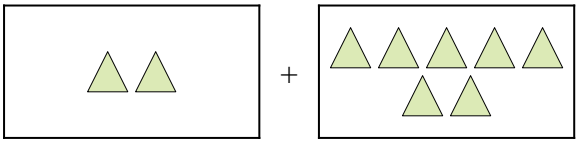

9) 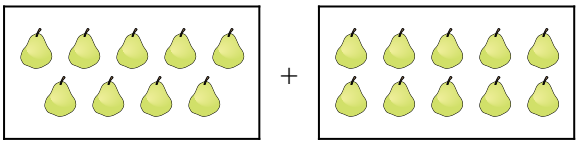

10) 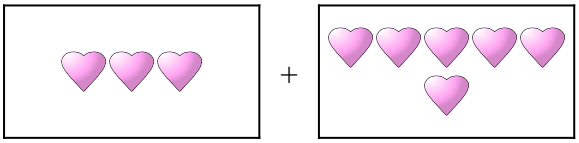

Answers

1. _____
2. _____
3. _____
4. _____
5. _____
6. _____
7. _____
8. _____
9. _____
10. _____

1-10	90	80	70	60	50	40	30	20	10	0

Matching Addition

Name: **Answer Key**

Express the visual problem as an equation with answer.

1) 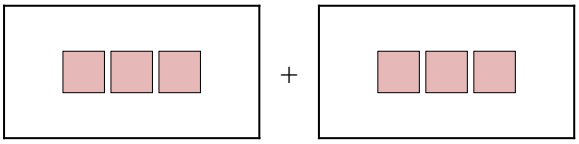

2) 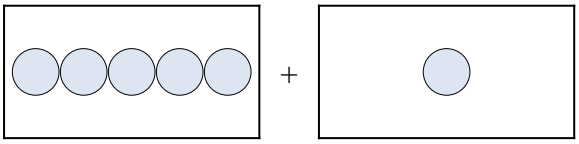

3) 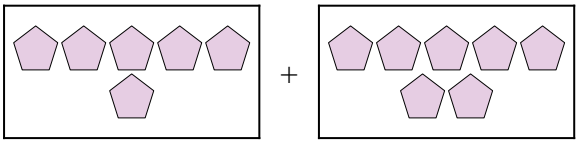

4) 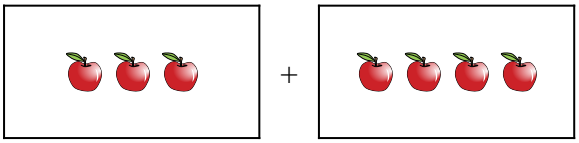

5) 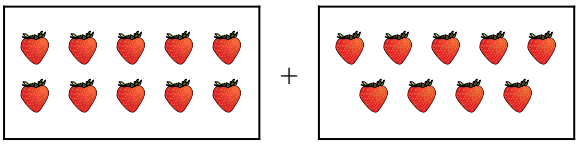

6) 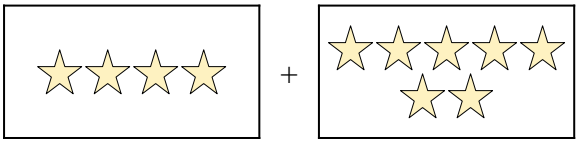

7) 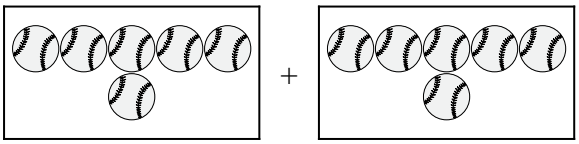

8) 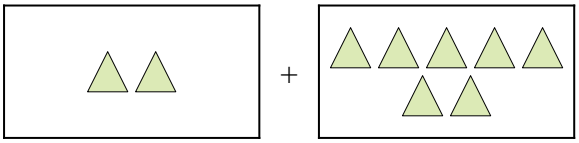

9) 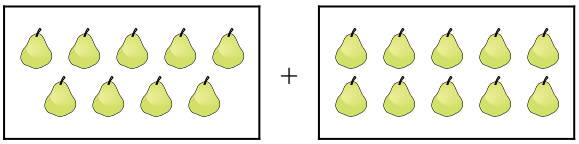

10) 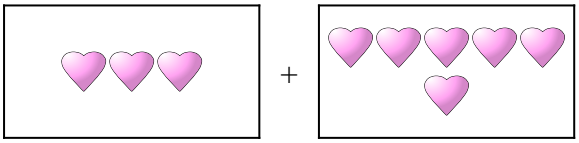

Answers

1. **3 + 3 = 6**
2. **5 + 1 = 6**
3. **6 + 7 = 13**
4. **3 + 4 = 7**
5. **10 + 9 = 19**
6. **4 + 7 = 11**
7. **6 + 6 = 12**
8. **2 + 7 = 9**
9. **9 + 10 = 19**
10. **3 + 6 = 9**

1-10	90	80	70	60	50	40	30	20	10	0